Centre Number						Candidate Number				
Surname										
Other Names										
Candidate Signature										

For Examiner's Use	
Examiner's Initials	
Question	Mark
1	
2	
3	
4	
5	
6	
7	
8	
9	
10	
11	
12	
TOTAL	

General Certificate of Secondary Education
June 2015

Music 42701

Unit 1 Listening to and Appraising Music

Friday 5 June 2015 9.00 am to 10.00 am

You will need no other materials.

Time allowed
- 1 hour

Instructions
- Use black ink or black ball-point pen. You may use pencil for music notation.
- Fill in the boxes at the top of this page.
- Answer **all** questions.
- You must answer the questions in the spaces provided. Do not write outside the box around each page or on blank pages.
- Do all rough work in this book. Cross through any work you do not want to be marked.
- If you need extra paper, use the Supplementary Answer Sheets.

Information
- The marks for questions (or part questions) are shown in brackets.
- The maximum mark for this paper is 80.
- You have **three** minutes to read through the paper before the CD is played.
- There will be suitable pauses for you to read and answer the questions.
- You are not required to use full sentences in your answers but may respond using phrases and key words.

A

Do not write outside the box

Areas of Study: Rhythm & Metre/Harmony & Tonality/Structure & Form

1 This excerpt will be played four times.

You may find it helpful to tick a box each time you hear the excerpt.

☐ ☐ ☐ ☐

These are the lyrics for this excerpt.

Chorus of I'm Gonna Be (500 miles) – The Proclaimers
cannot be reproduced here due to third-party copyright constraints.

1 (a) The first chord is the tonic chord (chord I) in E major.
Name the other two chords used in this excerpt.

[2 marks]

.....

.....

1 (b) Name the cadence heard at the end of line 4.

[1 mark]

.....

1 (c) Which **one** of the following best fits the form of this excerpt?
Circle your answer.

[1 mark]

A^1 A^2 A^3 A^4 **A^1 B^1 A^2 B^2** **A^1 B A^2 C** **A B C D**

Do not write outside the box

1 (d) What is the time signature of this excerpt?

[1 mark]

.....

1 (e) Describe the rhythm of the accompaniment.

[1 mark]

.....

6

Turn over for the next question

Do not write outside the box

Areas of Study: Rhythm & Metre/Texture & Melody/Timbre & Dynamics/Structure & Form

2 You will hear two excerpts.

Excerpt A

This excerpt will be played twice.

You may find it helpful to tick a box each time you hear the excerpt.

☐ ☐

2 (a) Name the solo drum heard at the beginning of this excerpt.

[1 mark]

.....

2 (b) When other drums join in, which **two** of the following are heard?
Circle your answers.

[2 marks]

hemiola **ostinato** **polyrhythm**

rubato **Scotch snap**

Do not write outside the box

Excerpt B

This excerpt will be played three times.

You may find it helpful to tick a box each time you hear the excerpt.

☐ ☐ ☐

2 (c) Which of the following best fits the form of this excerpt?
Circle your answer.

[1 mark]

arch-shape **binary**

call and response **ternary**

2 (d) Which **two** of the following best describe features of this excerpt?
Circle your answers.

[2 marks]

a cappella **canon** **contrapuntal**

homophonic **unison**

2 (e) Which type of voices are singing in this excerpt?
Circle your answer.

[1 mark]

boys' voices **ladies' voices**

men's voices **mixed voices**

7

Turn over for the next question

Do not write outside the box

Areas of Study: Rhythm & Metre/Harmony & Tonality/Texture & Melody/Timbre & Dynamics

3 This excerpt will be played five times.

You may find it helpful to tick a box each time you hear the excerpt.

☐ ☐ ☐ ☐ ☐

3 (a) The melody is heard twice. Which of the following pitch outlines matches the shape of this melody each time it occurs?
Tick your answer.

[1 mark]

A

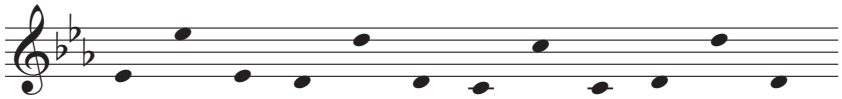

☐

B

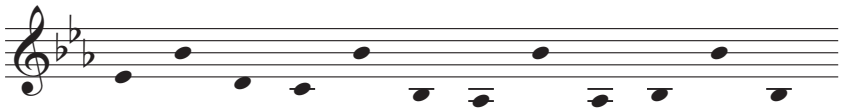

☐

C

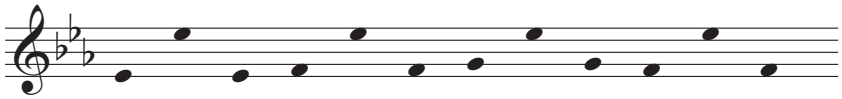

☐

D

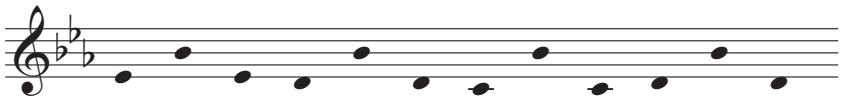

☐

3 (b) Name the instruments which play this melody.

[1 mark]

.....

3 (c) What is the time signature of this excerpt?

[1 mark]

.....

Do not write outside the box

3 (d) Which Italian term best describes the tempo of this music?

[1 mark]

.....

3 (e) What is the tonality of this excerpt?

[1 mark]

.....

5

Turn over for the next question

Do not write outside the box

Areas of Study: Rhythm & Metre/Harmony & Tonality/Texture & Melody/Timbre & Dynamics

4 This excerpt will be played five times.

You may find it helpful to tick a box each time you hear the excerpt.

☐ ☐ ☐ ☐ ☐

4 (a) Which of the following rhythms matches the opening **bass** part?
Tick your answer.

[1 mark]

A 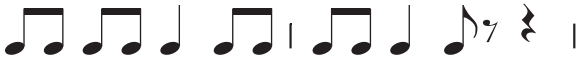 ☐

B 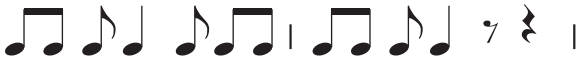 ☐

C 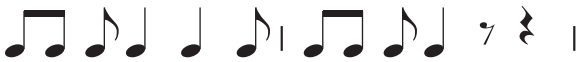 ☐

D 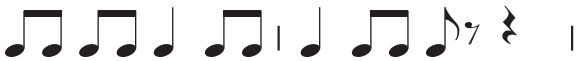 ☐

4 (b) Which of the following best describes the melodic movement of this bass pattern?
Circle your answer.

[1 mark]

chromatic **conjunct** **pentatonic** **triadic**

4 (c) Name the instrument playing the melody.

[1 mark]

.....

Do not write outside the box

4 (d) What is the tonality of this music?

[1 mark]

.....

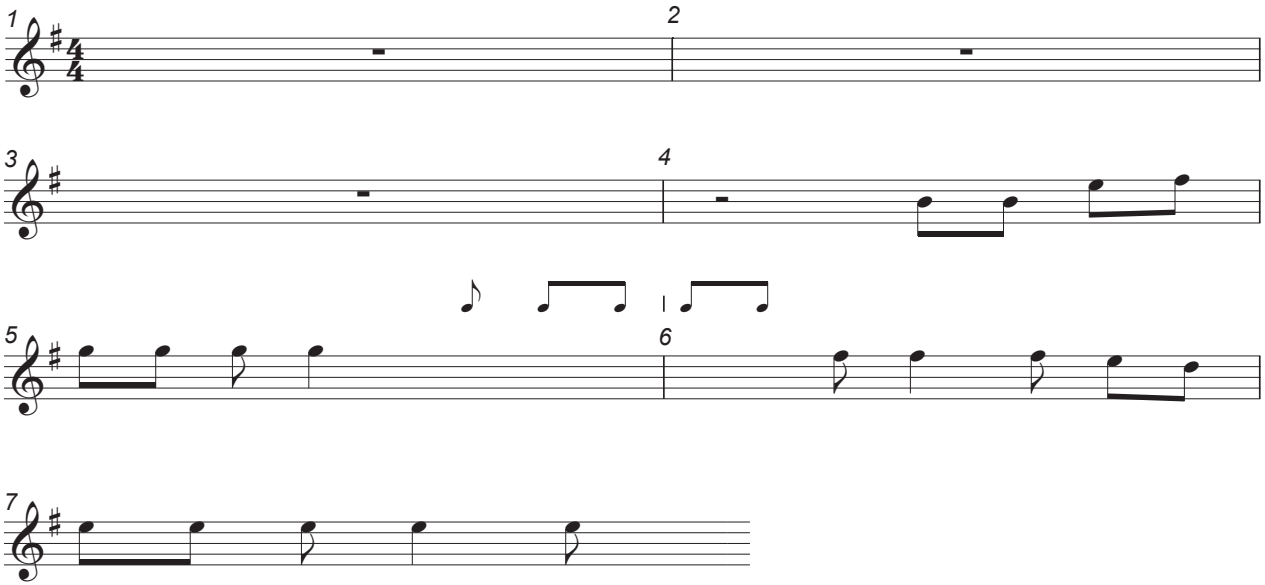

4 (e) Here is the score of the first 7 bars of the melody.
Complete this melody in bars 5 and 6 using the given rhythm.

[5 marks]

Excerpt continues

9

Turn over for the next question

Do not write outside the box

Areas of Study: Rhythm & Metre/Texture & Melody/Timbre & Dynamics

5 This excerpt will be played four times.

You may find it helpful to tick a box each time you hear the excerpt.

☐ ☐ ☐ ☐

5 (a) Describe the texture of this excerpt.

[1 mark]

.....

5 (b) Which of the following best describes the melody?
Circle your answer.

[1 mark]

chromatic **diatonic** **modal** **pentatonic**

5 (c) Which of the following best describes the bass line?
Tick your answer.

[1 mark]

A Always rising ☐

B Mainly rising with some falling ☐

C Always falling ☐

D Mainly falling with some rising ☐

Do not write outside the box

5 (d) On which beat or beats of the bar are chords played in the accompaniment?

[1 mark]

.....

5 (e) What name is given to the ensemble playing this excerpt?

[1 mark]

.....

5

Turn over for the next question

Do not write outside the box

Areas of Study: Rhythm & Metre/Texture & Melody/Timbre & Dynamics/Structure & Form

6 You will hear two excerpts. Each excerpt will be played three times.

Comment on these two versions of the same music, referring to any of the following: **dynamics**, **metre**, **rhythm**, **structure** and/or **texture**.

Excerpt A

You may find it helpful to tick a box each time you hear the excerpt.

[4 marks]

☐ ☐ ☐

6 (a) .....

.....

.....

.....

.....

.....

.....

.....

Do not write outside the box

Excerpt B

You may find it helpful to tick a box each time you hear the excerpt.

[4 marks]

☐ ☐ ☐

6 (b) .....

.....

.....

.....

.....

.....

.....

.....

8

Turn over for the next question

Do not write outside the box

Areas of Study: Harmony & Tonality/Texture & Melody/Timbre & Dynamics

7

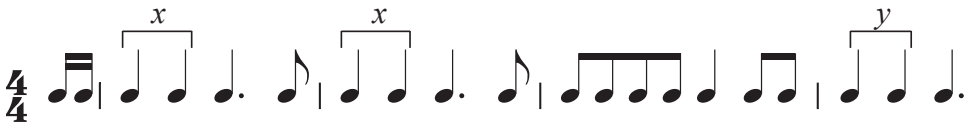

You will hear two excerpts.

Excerpt A

This excerpt will be played five times.

You may find it helpful to tick a box each time you hear the excerpt.

☐ ☐ ☐ ☐ ☐

Here is the rhythm of the opening melody.

7 (a) Which family of instruments plays this excerpt?

[1 mark]

.....

7 (b) How many different chords are played in this excerpt?

[1 mark]

.....

Do not write outside the box

7 (c) Name the melodic intervals heard at the points marked x and y on the printed rhythm.

[2 marks]

x .....

y .....

7 (d) On which note of the scale does the opening melody end?
Circle your answer.

[1 mark]

first **third** **fifth** **seventh**

Turn over for the questions on Excerpt B

Do not write outside the box

Excerpt B

This excerpt will be played three times.

You may find it helpful to tick a box each time you hear the excerpt.

☐ ☐ ☐

7 (e) How many vocal parts can be heard at the beginning of the excerpt?

[1 mark]

.....

7 (f) Which of the following best describes the harmony of this excerpt?
Tick your answer.

[1 mark]

A It is consonant all the way through. ☐

B It is consonant at first and then becomes dissonant. ☐

C It is dissonant at first and then becomes consonant. ☐

D It is dissonant all the way through. ☐

Do not write outside the box

7 (g) Describe the texture of this excerpt.

[1 mark]

.....

7 (h) Which type of choir is singing this excerpt?
Circle your answer.

[1 mark]

boys' choir **ladies' choir**

male voice choir **mixed voice choir**

9

Turn over for the next question

Do not write outside the box

Areas of Study: Rhythm & Metre/Texture & Melody/Timbre & Dynamics

8 You will hear two excerpts.

Excerpt A

This excerpt will be played twice.

You may find it helpful to tick a box each time you hear the excerpt.

☐ ☐

8 (a) Which **two** of the following are heard in the melody?
Circle your answers.

[2 marks]

augmentation **glissando** **mordent**

retrograde **triadic movement**

8 (b) What is the texture of this excerpt?

[1 mark]

.....

Do not write outside the box

Excerpt B

This excerpt will be played three times.

You may find it helpful to tick a box each time you hear the excerpt.

☐ ☐ ☐

8 (c) Which of the following voices is singing this excerpt?
Circle your answer.

[1 mark]

soprano **alto** **tenor** **bass**

8 (d) What is the time signature of this music?

[1 mark]

.....

8 (e) Which rhythmic device can be heard in the bass?

[1 mark]

.....

6

Turn over for the next question

Do not write outside the box

Areas of Study: Harmony & Tonality/Texture & Melody/Structure & Form

9

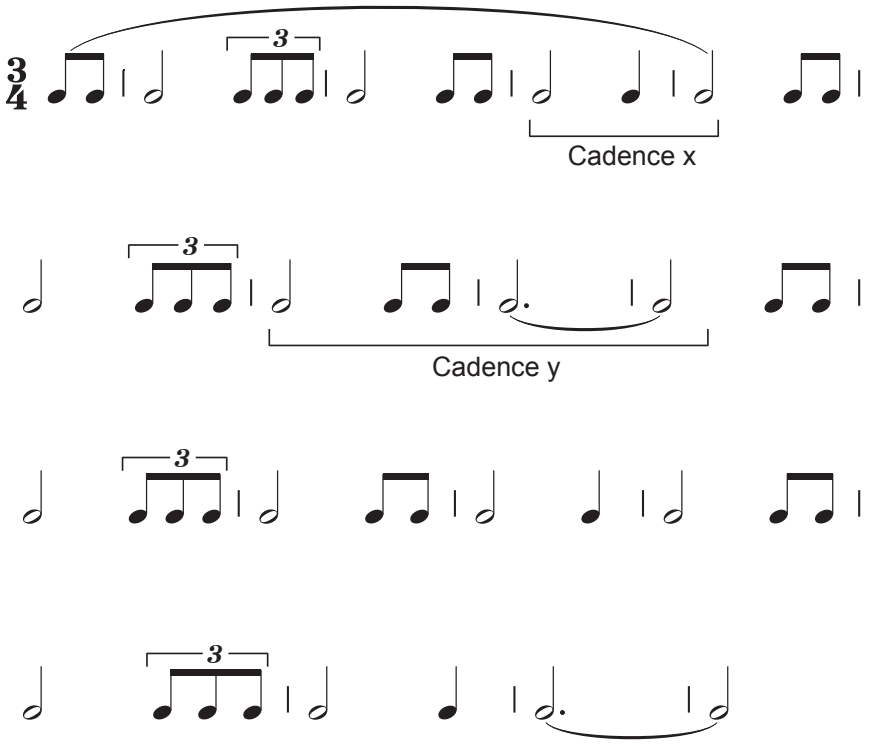

This excerpt will be played four times.

You may find it helpful to tick a box each time you hear the excerpt.

☐ ☐ ☐ ☐

The rhythm of the melody of this excerpt is given below.

9 (a) The first phrase has been indicated above. Add phrase marks to the remaining bars.

[3 marks]

Do not write outside the box

9 (b) Which **one** of the following best describes the melodic movement of this excerpt? Circle your answer.

[1 mark]

chromatic **pentatonic** **scalic** **triadic**

9 (c) Name the cadences as marked on the printed rhythm.

[2 marks]

Cadence x .....

Cadence y .....

6

Turn over for the next question

Do not write outside the box

Areas of Study: Harmony & Tonality/Texture & Melody/Timbre & Dynamics

10 This excerpt will be played five times.

You may find it helpful to tick a box each time you hear the excerpt.

☐ ☐ ☐ ☐ ☐

These are the lyrics for this excerpt.

Lines 1–8 of In Enterprise of Martial Kind – Gilbert and Sullivan cannot be reproduced here due to third-party copyright constraints.

10 (a) What happens to the dynamics during the instrumental introduction?

[1 mark]

.....

10 (b) At the end of line 2, which of the following intervals is sung to the word 'fighting'? Circle your answer.

[1 mark]

second **fourth** **sixth** **octave**

10 (c) How many different chords are played in lines 1 – 4?

[1 mark]

.....

Do not write outside the box

10 (d) What harmonic device is used from the beginning of the excerpt until the end of line 4?

[1 mark]

.....

10 (e) In line 6, name the interval sung to the words 'fore, O –'.

[1 mark]

.....

10 (f) Name the final cadence.

[1 mark]

.....

6

Turn over for the next question

There are no questions printed on this page

DO NOT WRITE ON THIS PAGE
ANSWER IN THE SPACES PROVIDED

Do not write outside the box

Areas of Study: Rhythm & Metre/Harmony & Tonality/Texture & Melody/Timbre & Dynamics

11 This excerpt will be played four times.

You may find it helpful to tick a box each time you hear the excerpt.

☐ ☐ ☐ ☐

11 (a) Name the instrument playing the melody.

[1 mark]

.....

11 (b) Which family of instruments is accompanying the melody?

[1 mark]

.....

11 (c) What playing technique is used by the accompanying instruments at the beginning of the excerpt?

[1 mark]

.....

11 (d) When the melody ends, what ornament is played by the clarinets?

[1 mark]

.....

11 (e) What is the tonality of this music?

[1 mark]

.....

11 (f) What is the time signature of this excerpt?

[1 mark]

.....

6

Do not write outside the box

Areas of Study: Rhythm & Metre/Harmony & Tonality/Timbre & Dynamics

12 This excerpt will be played five times.

You may find it helpful to tick a box each time you hear the excerpt.

☐ ☐ ☐ ☐ ☐

The music is in 4/4. Each of the numbered boxes printed below represents one bar of music.

12 (a) Put the following letters in the correct bar to show where each of these features is heard:

[4 marks]

w = first time a minor chord is heard

x = first entry of the singer

y = first entry of backing vocals

z = first time the backing vocals sing 'Ooh'

1	2	3	4	5	6	7	8

9	10	11	12

12 (b) During the instrumental introduction, how many different chords are played in each bar?

[1 mark]

.....

Do not write outside the box

12 (c) After the entry of the singer, on which beats of the bar are the chords mostly played?

[1 mark]

.....

12 (d) Which of the following rhythms is played by the guitar in bar 12?
Tick your answer.

[1 mark]

A 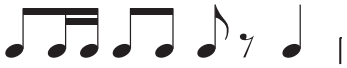 ☐

B 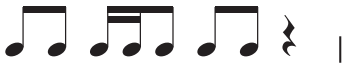 ☐

C 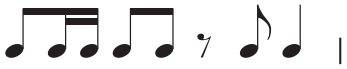 ☐

D 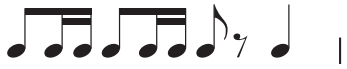 ☐

7

END OF QUESTIONS

There are no questions printed on this page

DO NOT WRITE ON THIS PAGE
ANSWER IN THE SPACES PROVIDED

Acknowledgement of copyright-holders and publishers

Permission to reproduce all copyright material has been applied for. In some cases, efforts to contact copyright-holders have been unsuccessful and AQA will be happy to rectify any omissions of acknowledgements in future papers if notified.

Question 1 7243 5 92159 2 1
Lyrics: Words and music by Charles Stobo Reid and Craig Morris Reid © Zoo Music Ltd. (PRS) All rights administered by WB Music Corp.

Question 2 MANTCD015

Question 3 BBCMM360

Question 4 EUCD 1698

Question 5 2564 60822-2

Question 6 Excerpt A: ABMMCD 1372
Excerpt B: 5249865262

Question 7 Excerpt A: Chandos CHAN 9493
Excerpt B: Decca 4764814

Question 8 BRGNET10191CD

Question 9 7243 5 27045 2

Question 10 7243 5 86655 2 9

Question 11 BBCMM106

Question 12 EMI 0946 3 55426 2 2 CD1

Copyright © 2015 AQA and its licensors. All rights reserved.